Pyramides additives

niveau 1 fiche 1

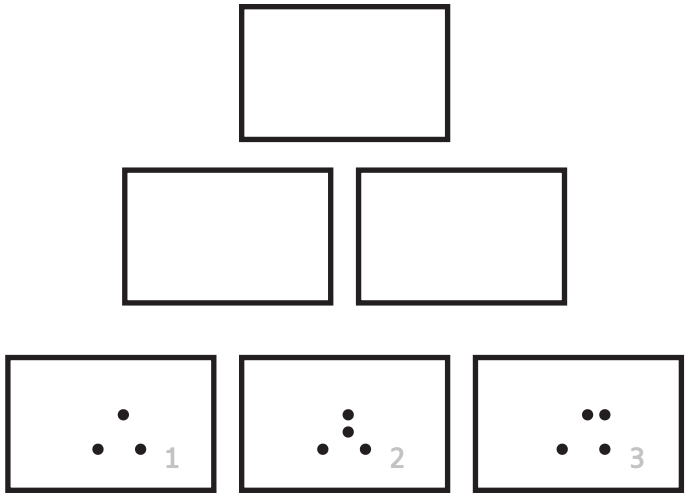

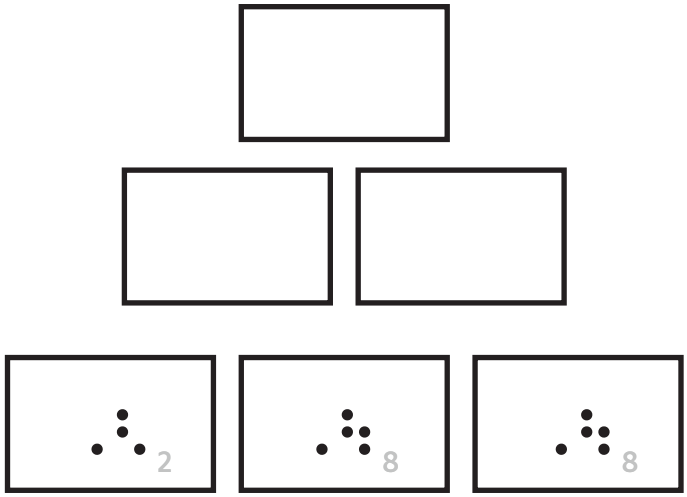

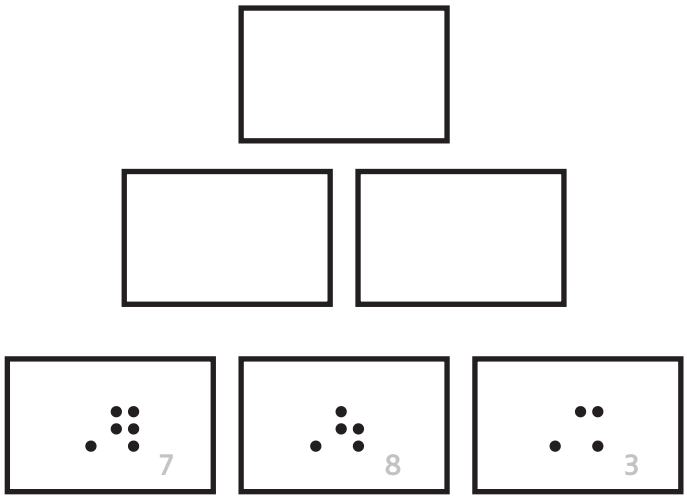

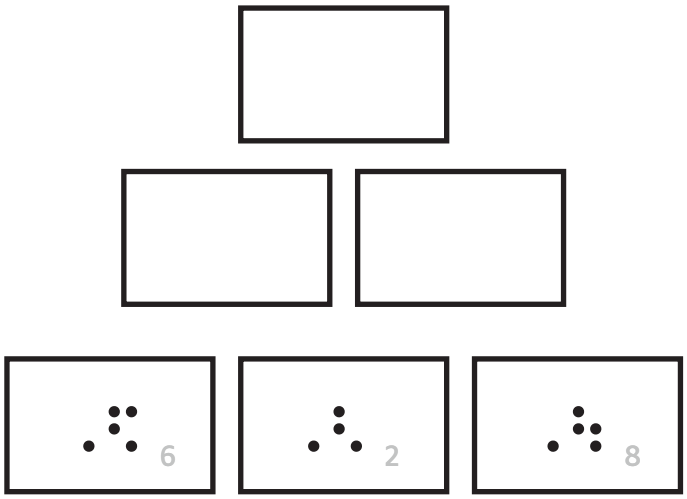

Complète la pyramide de façon à ce que chaque case contienne la somme des deux cases qui se trouvent au-dessous.

Pyramides additives

Pyramides additives
niveau 1 fiche 1 corrigé

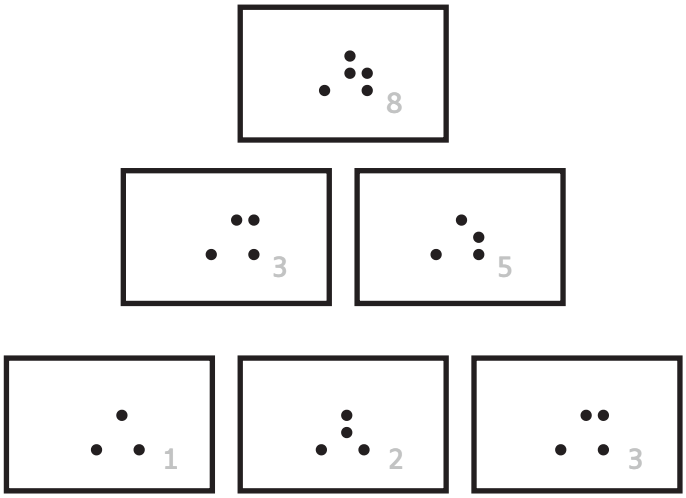

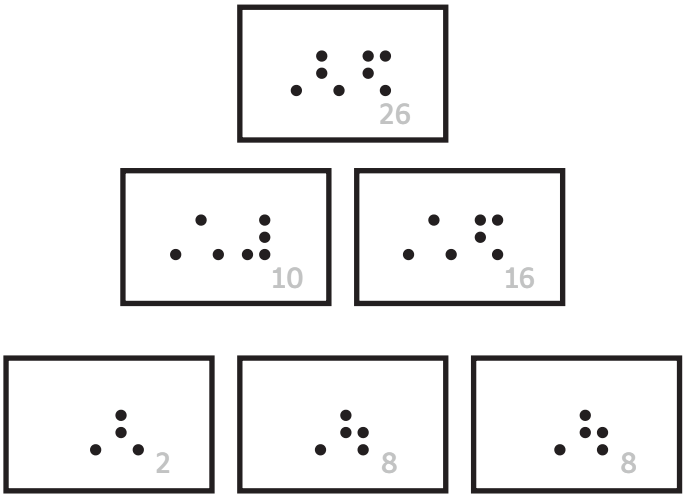

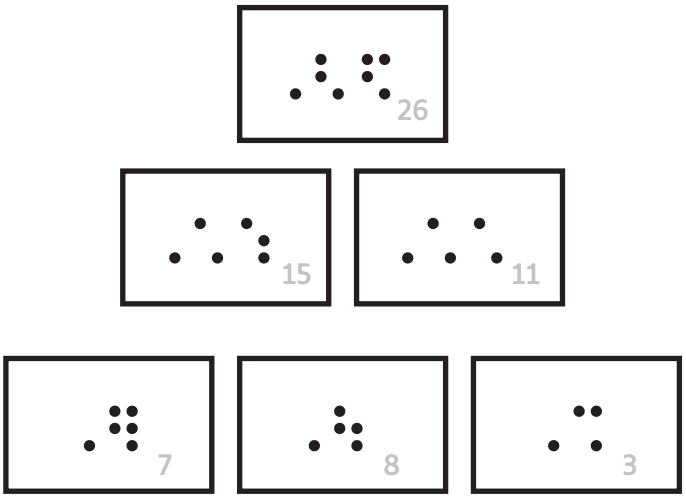

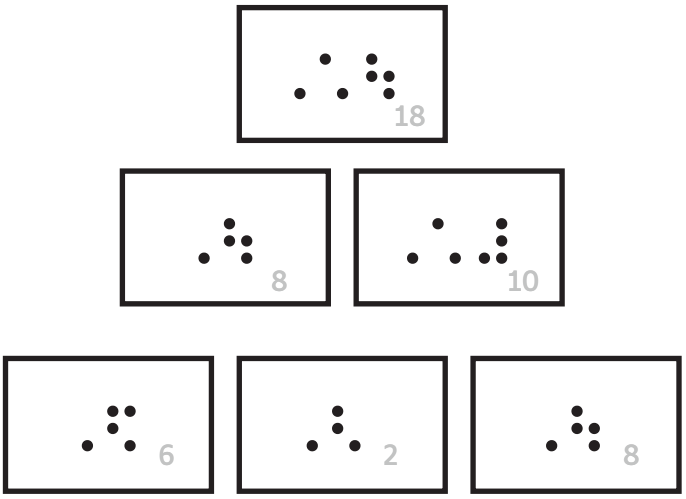

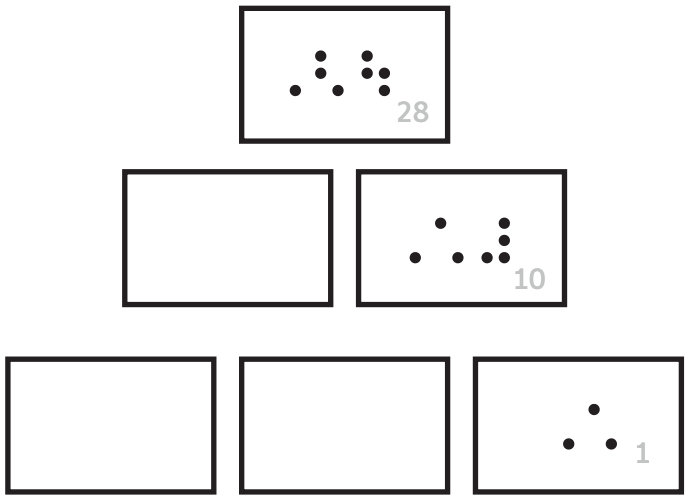

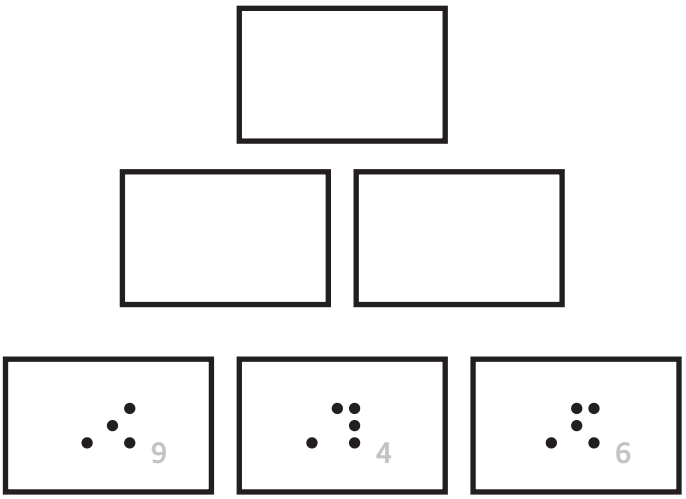

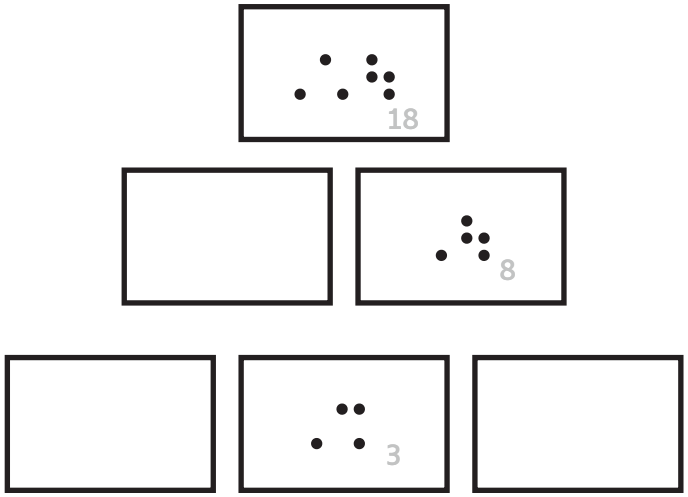

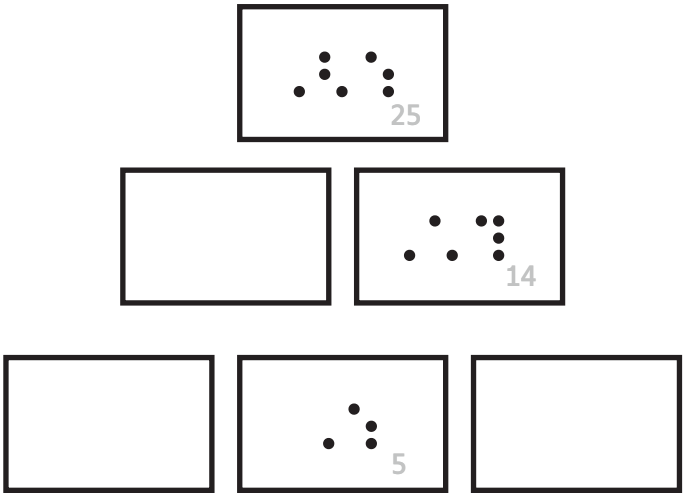

Complète la pyramide de façon à ce que chaque case contienne la somme des deux cases qui se trouvent au-dessous.

Pyramides additives
niveau 1 fiche 2 corrigé

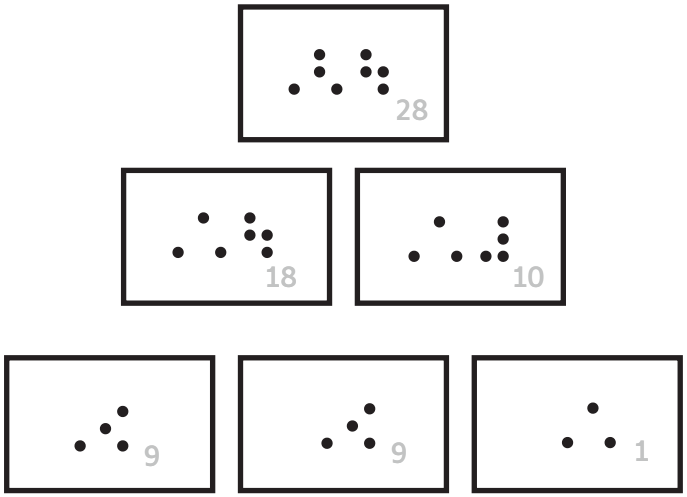

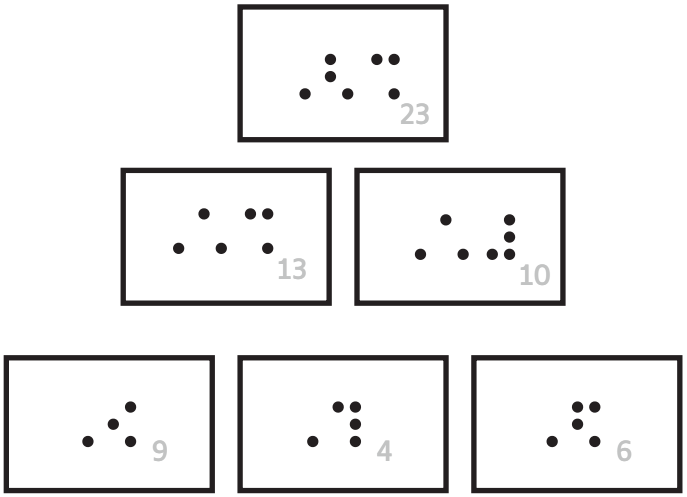

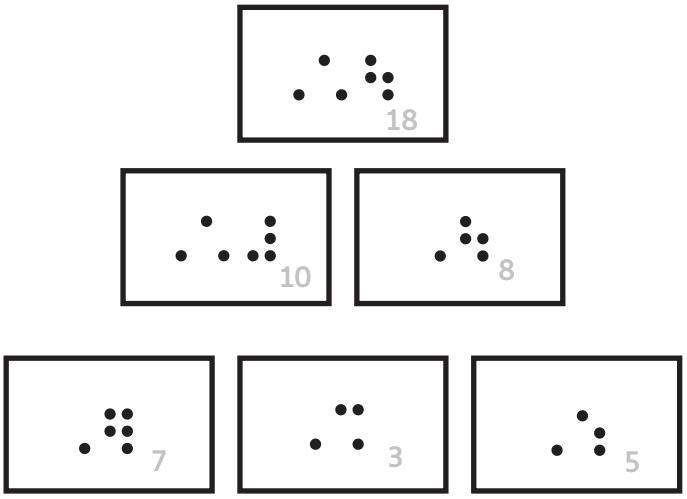

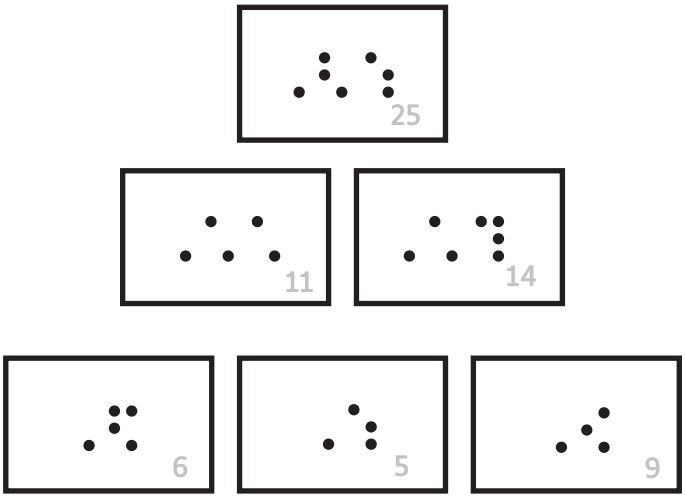